Exercise 23 PAGE NO: 238

1.

Solution

The pictograph of number of students who absented from the class during a week are given below.

Day	Number of absentees
Monday	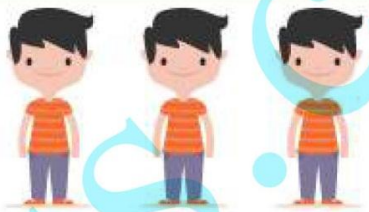
Tuesday	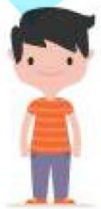
Wednesday	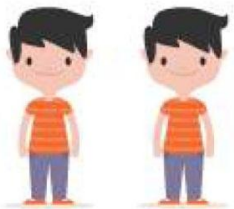
Thursday	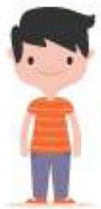
Friday	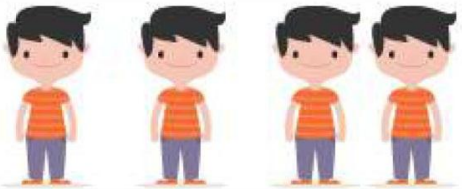

edugross.com

2.

Solution

The pictograph of number of stools in five rooms of a school are given below.

Room number	Number of stools
I	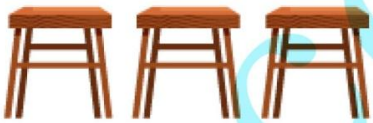
II	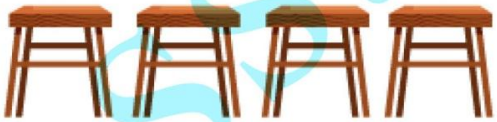
III	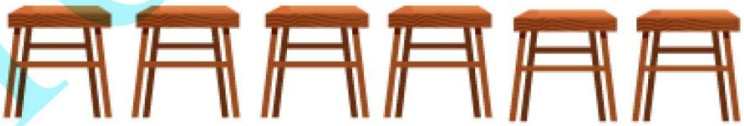
IV	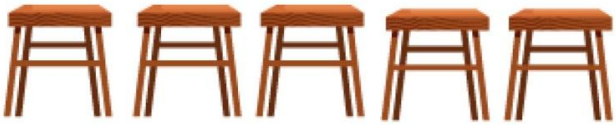
V	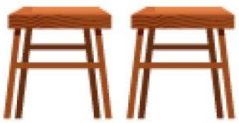

3.

Solution

edugross.com

The pictograph of number of students passed in various subjects are given below.

Subject	Number of students passed
English	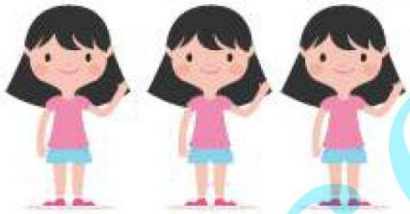
Mathematics	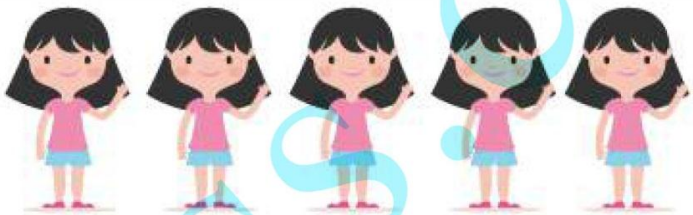
Hindi	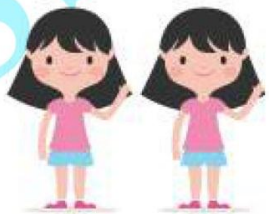
Drawing	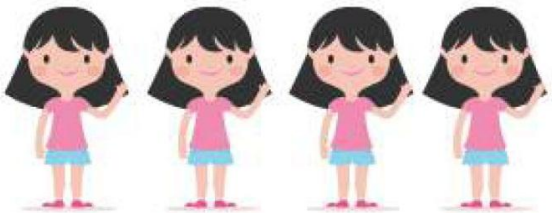

edugross.com