EDUGROSS
WISDOMISING KNOWLEDGE

Section A:

1:

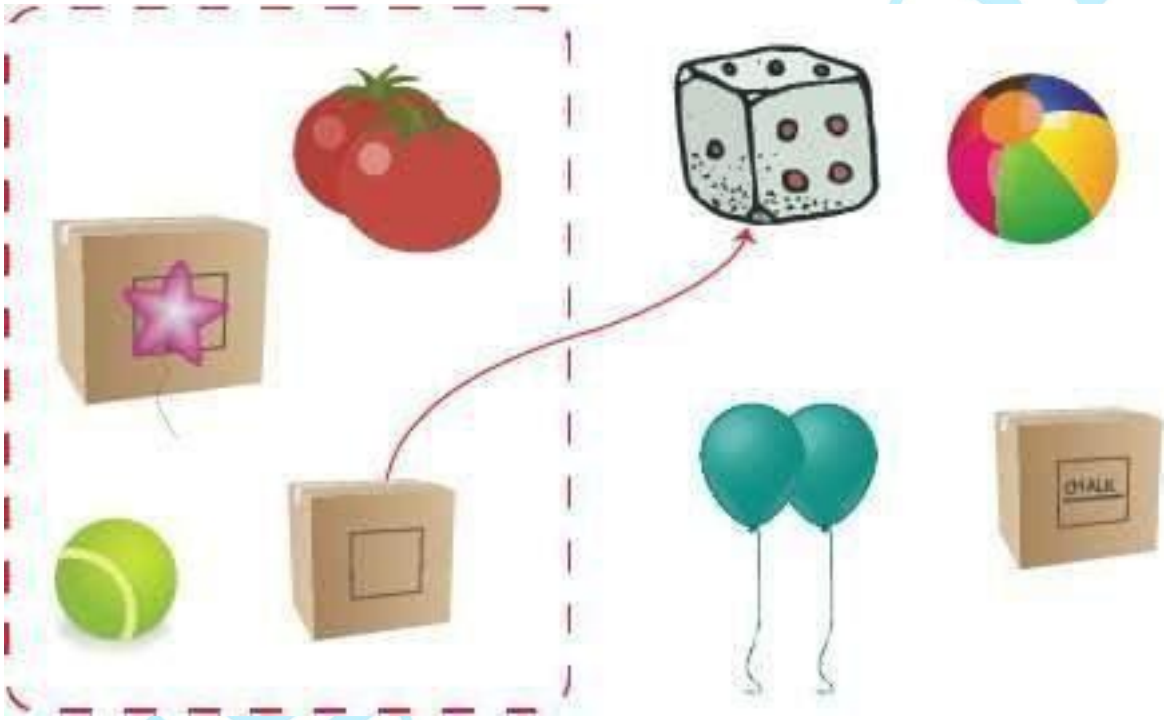

Match the similar shapes by drawing a line.

2:

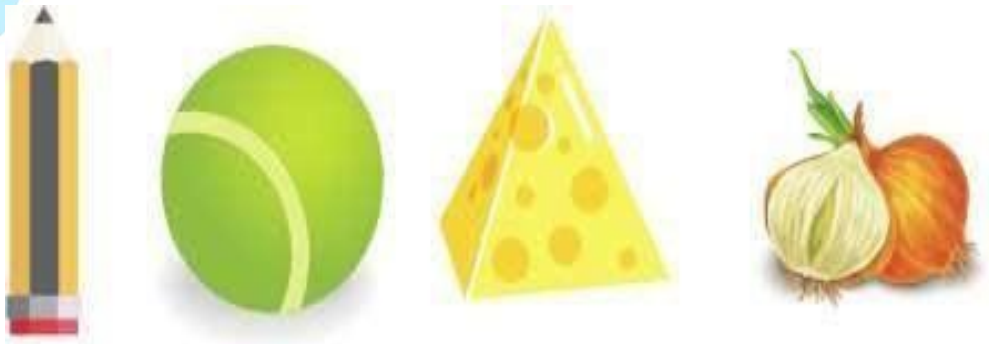

Tick the round object.

3:

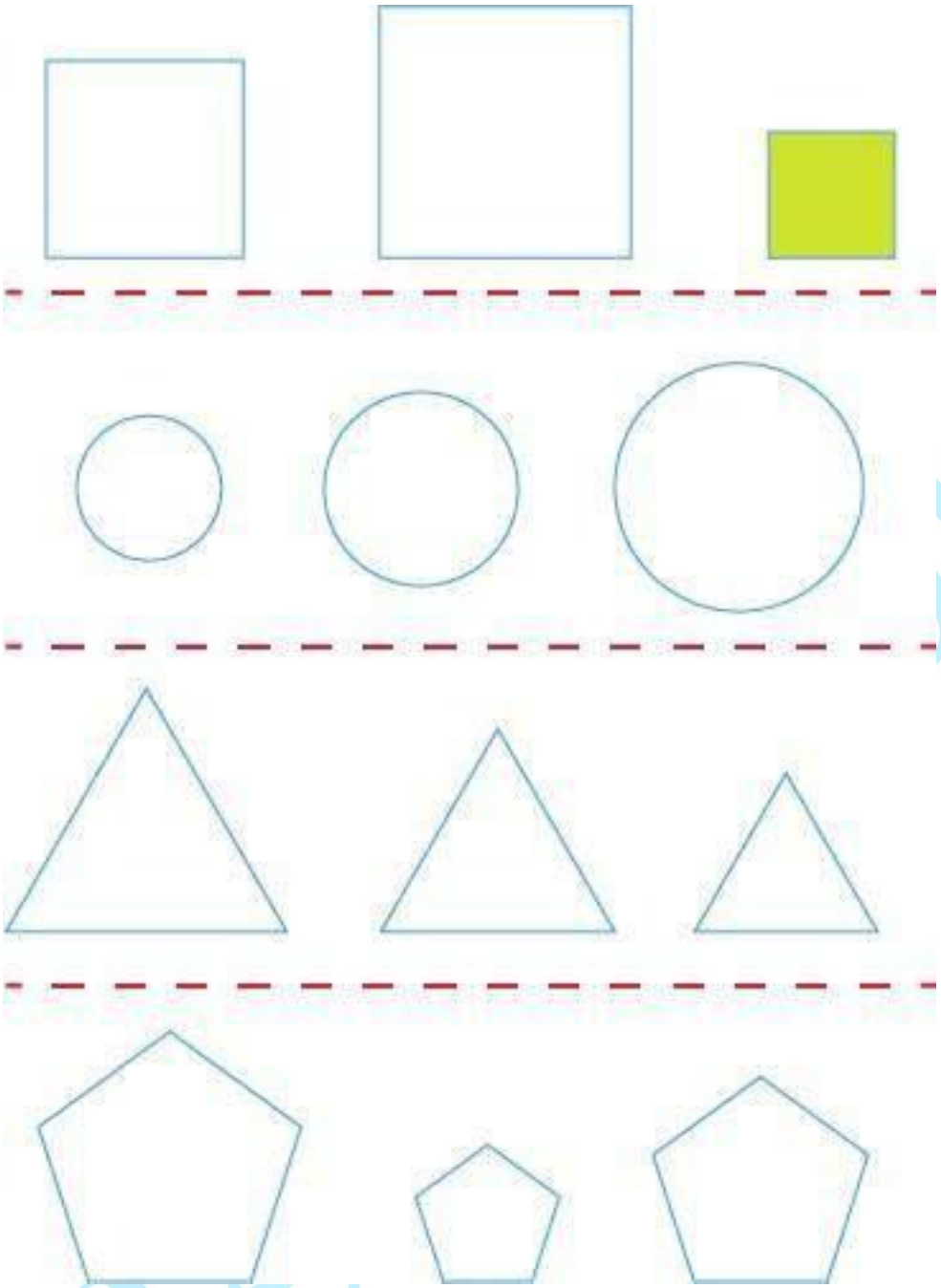

Colour the smallest shape (as shown for first question).

EDUGROSS
WISDOMISING KNOWLEDGE

4.

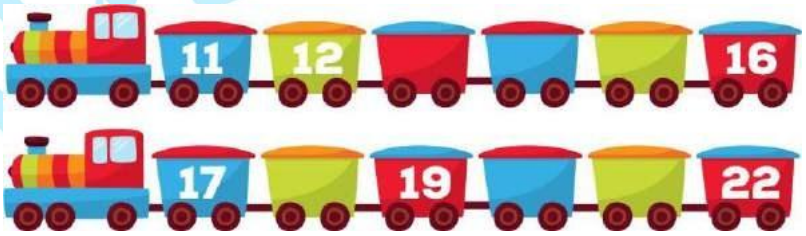

Fill in the missing numbers

5.

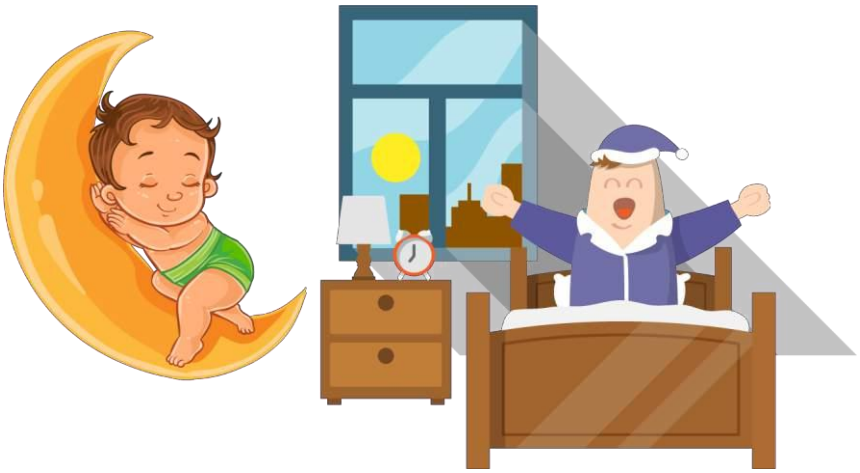

What time is it?

EDUGROSS
WISDOMISING KNOWLEDGE

_____ _____

6.

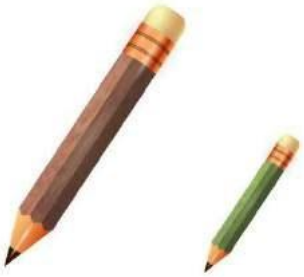

In the following images which is the longest pencil?

7.

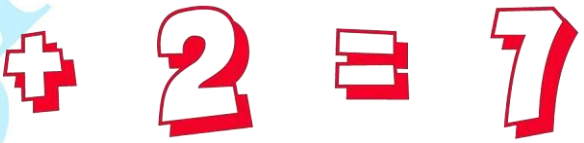

Solve ? + 2 = 7

8.

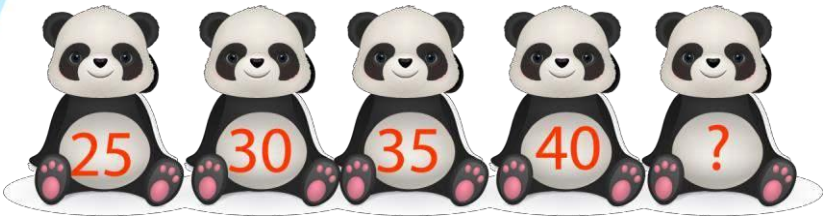

Find the Missing Number

edugross.com

EDUGROSS
WISDOMISING KNOWLEDGE

9.

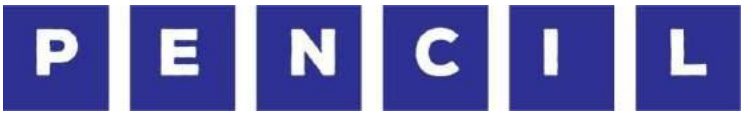

How many letters are there in the word 'PENCIL'?

10.

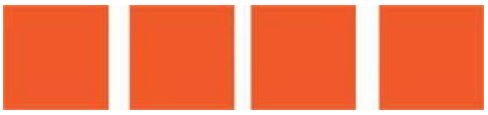

Name your friend who has a 4 letter Name

11. In the word 'PRIYA' how many times is the letter "A" repeated

12.

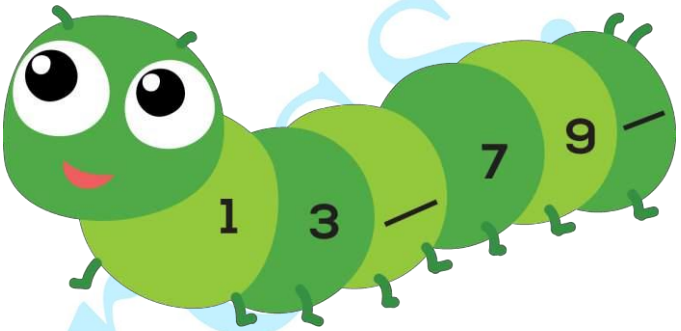

What is the next number in the following sequence of numbers?

13.

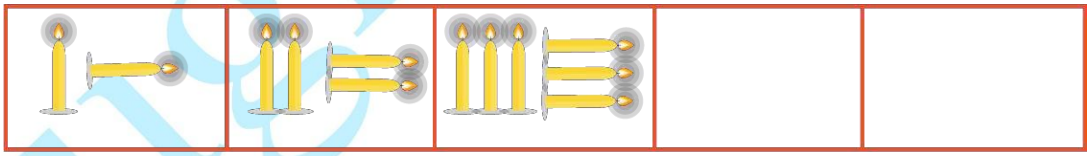

Build the sequence

14.

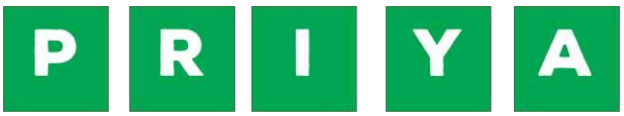

Identify the shape of the objects below

edugross.com

EDUGROSS
WISDOMISING KNOWLEDGE

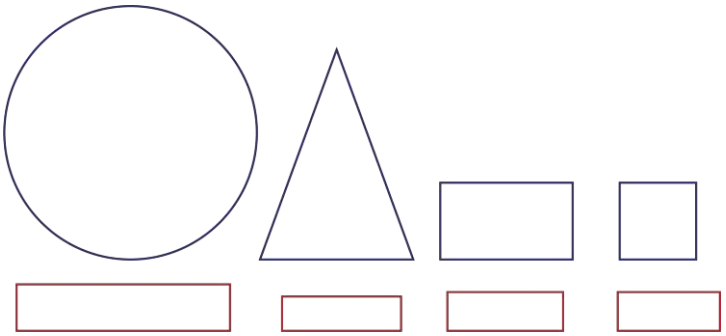

15.

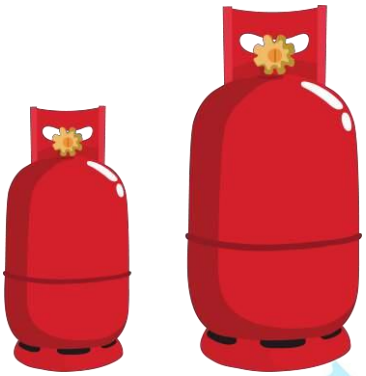

Circle the biggest cylinder.

16.

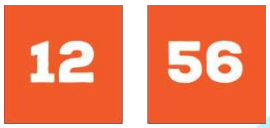

Which number is bigger?

_____

17.

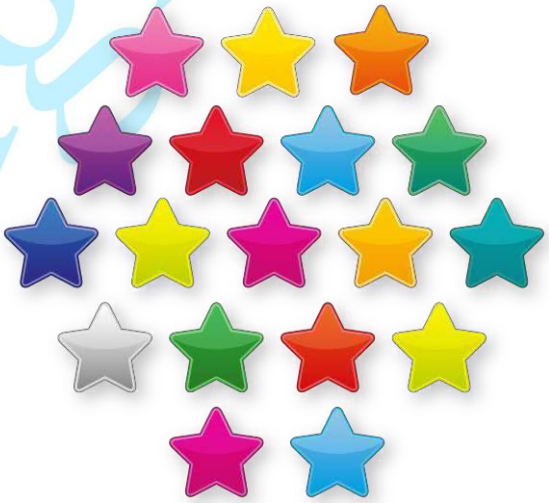

Draw a circle around any 7 stars?

.

18.

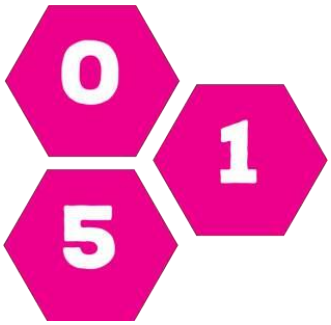

Circle the smallest number from the following?

edugross.com

EDUGROSS
WISDOMISING KNOWLEDGE

Section B:

1.

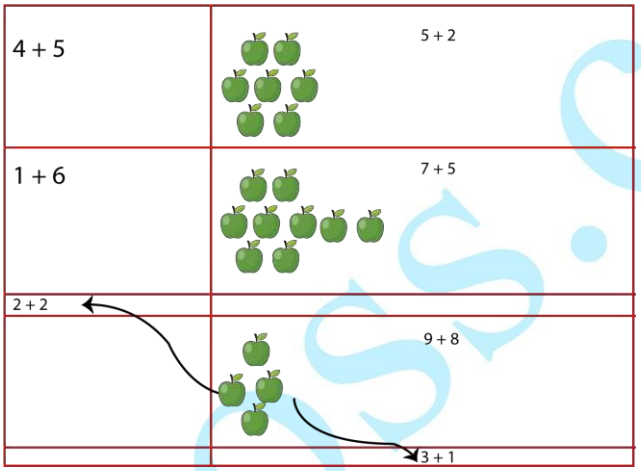

Match the following.

2. Match the following.

4 - 3	5
9 - 5	1
11 - 6	4

3.

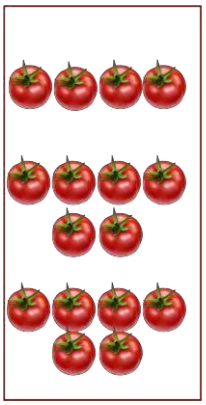

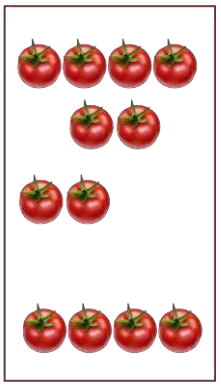

Identify the group with more tomatoes.

edugross.com

EDUGROSS
WISDOMISING KNOWLEDGE

edugross.com

4.

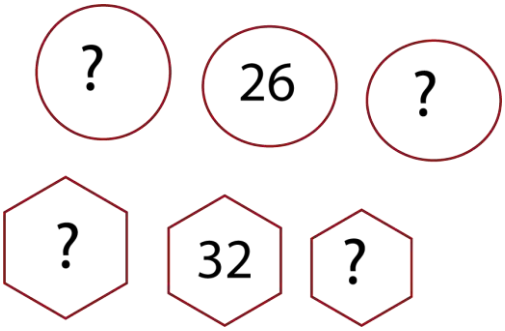

Write the numbers before and after 26 and 32

5. Pooja has 8 apples and Goutham has 10 apples. How many apples do they have altogether?

_____

6.

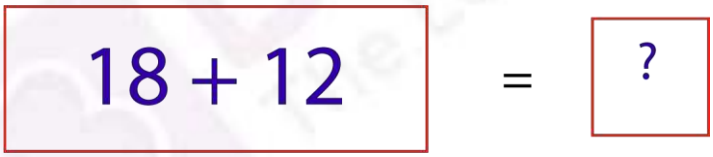

Add the Numbers.

7.

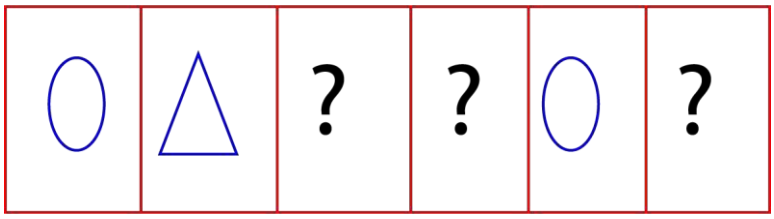

Identify the pattern and fill in the blanks.